Read and Colour the Fractions

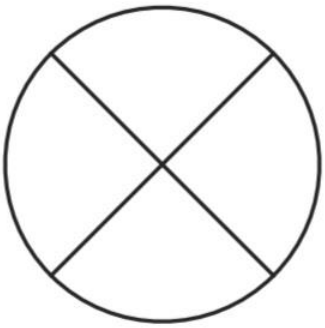

one quarter

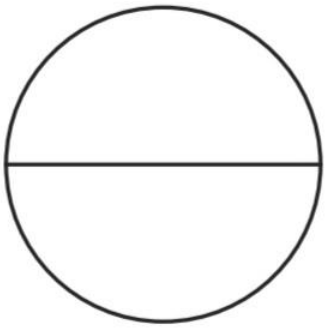

one half

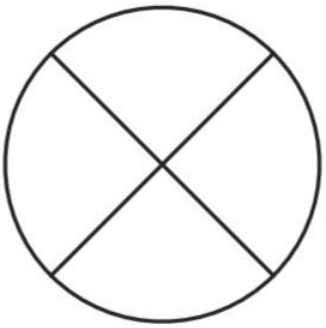

three quarters

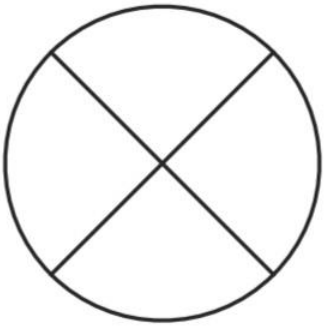

whole

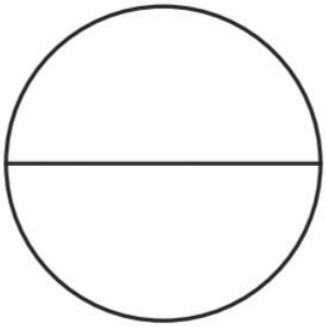

one half

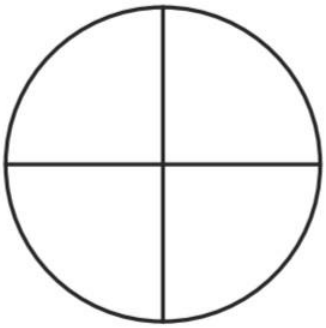

one quarter

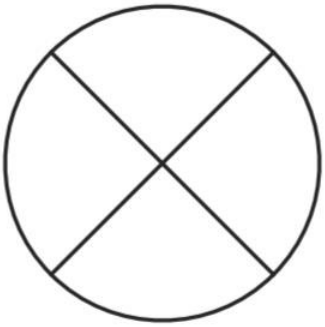

$\frac{1}{4}$

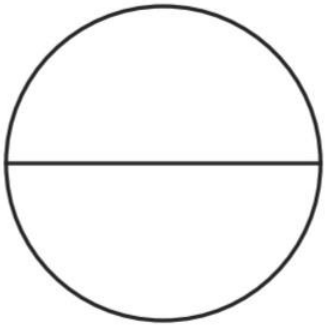

$\frac{1}{2}$

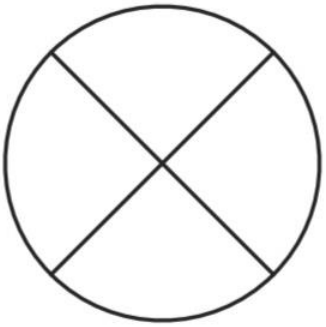

$\frac{3}{4}$

Halves and Quarters Fractions

Find the fractions of these numbers. Draw pictures to show your thinking.

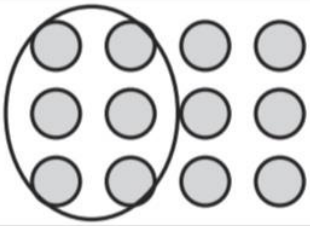

Here is an example:

$\frac{1}{2}$ of 12 = 6

Now it's your turn!

$\frac{1}{2}$ of 8 =		$\frac{1}{2}$ of 14 =	
$\frac{1}{4}$ of 12 =		$\frac{1}{2}$ of 18 =	
$\frac{1}{4}$ of 24 =		$\frac{1}{4}$ of 32 =	
$\frac{1}{4}$ of 20 =		$\frac{1}{2}$ of 24 =	

One quarter of each of these figures is shaded:

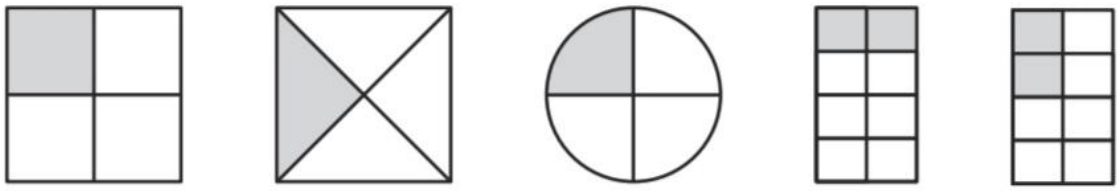

Colour one quarter of each of these shapes:

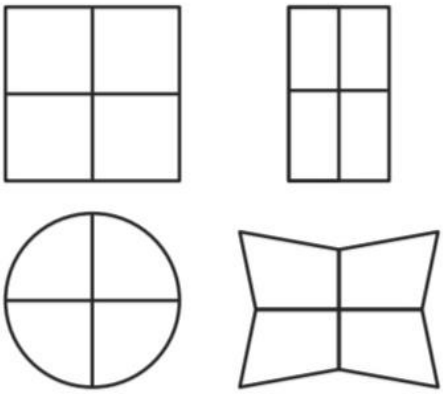

What number is a quarter of 4? _____

What number is a quarter of 8? _____

What number is a quarter of 12? _____

What number is a quarter of 16? _____

What number is a quarter of 20? _____

What number is a quarter of 40? _____

Colour one quarter of each of these groups of animals:

a.

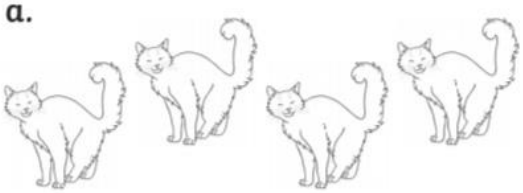

b.

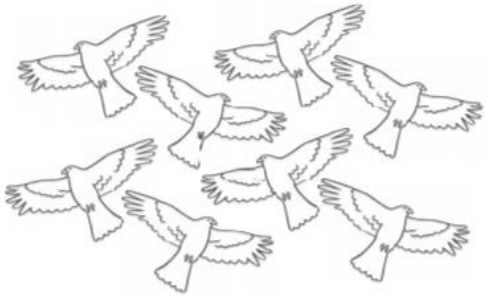

c.

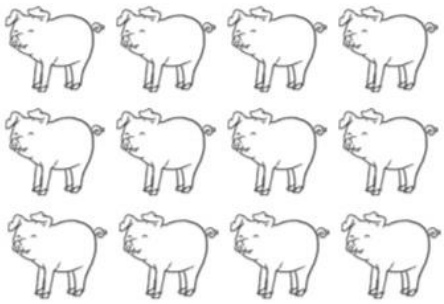

Find $\frac{1}{4}$s

Colour each quarter a different colour. How many colours will you need?

Share 8 apples into $\frac{1}{4}$s and draw them in the bags below.

Share 16 sweets into $\frac{1}{4}$s and draw them in the bags below.

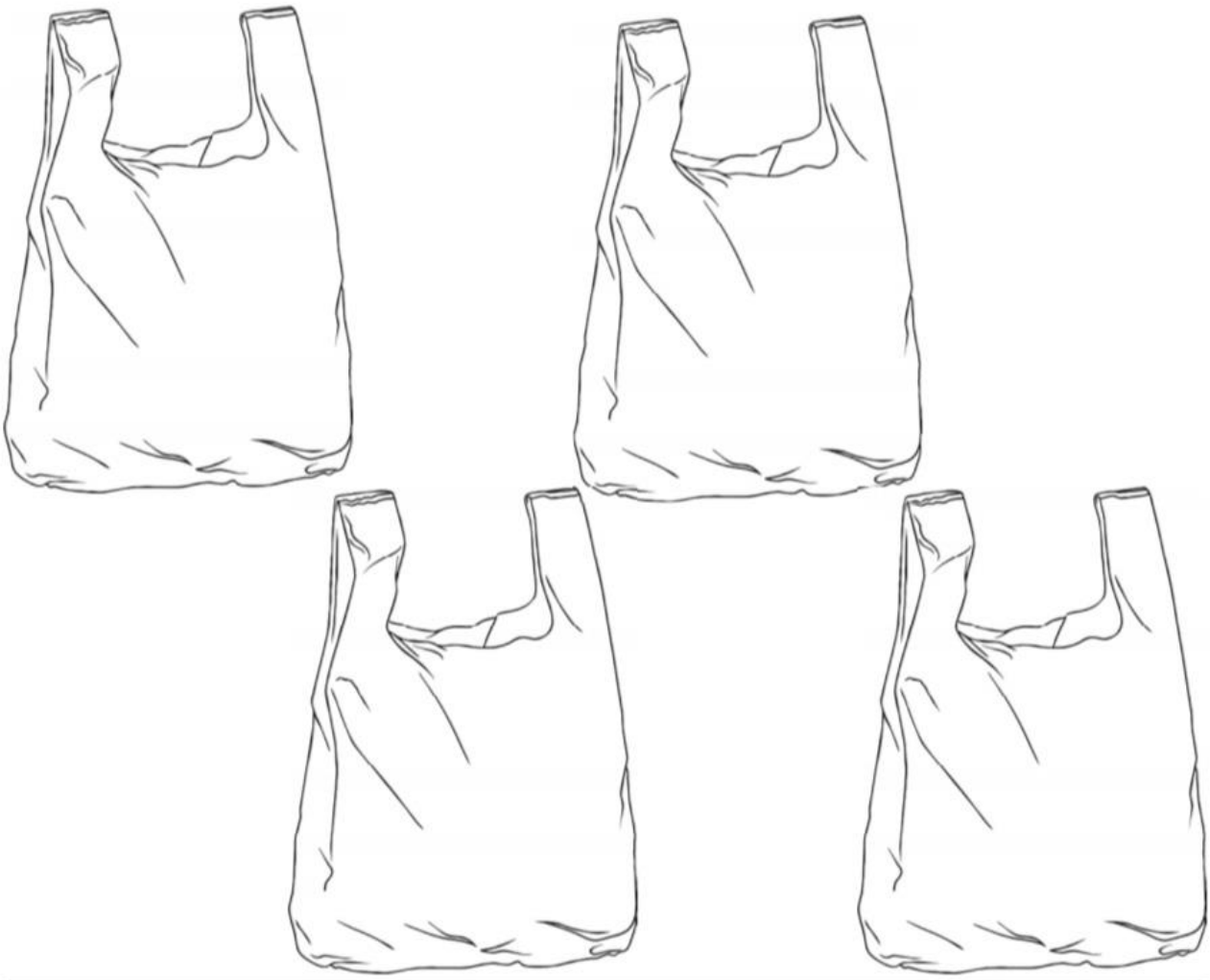

Colour $\frac{1}{4}$ of the chicks.

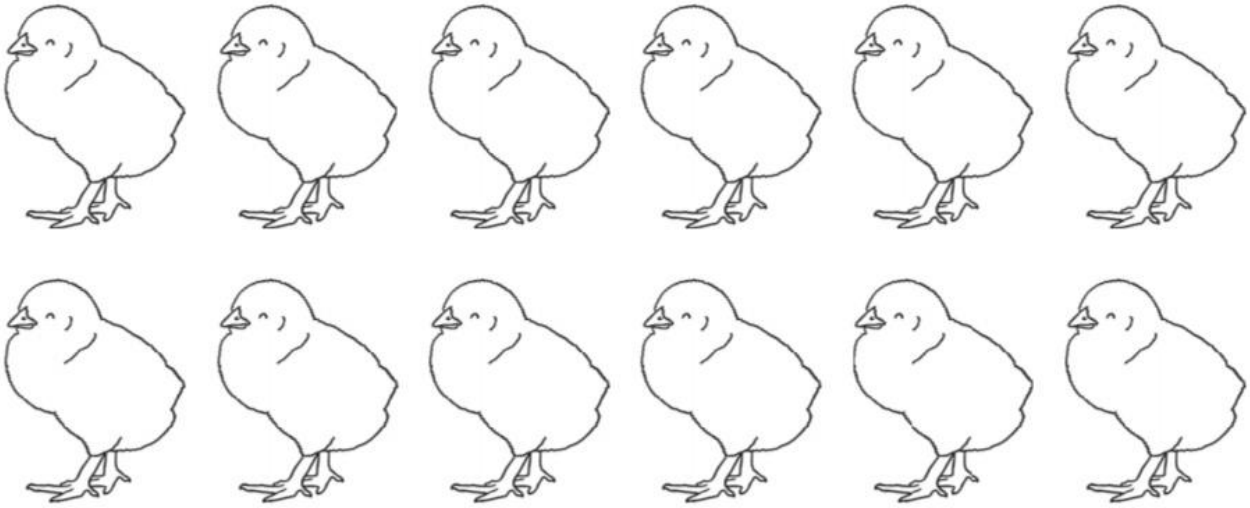

There are 20 children. $\frac{1}{4}$ of them are boys. Can you draw the boys?

twinkl.co.uk

Tables Sheet

1+1=2	Double 1 is 2	Half of 2 is 1
2+2=4	Double 2 is 4	Half of 4 is 2
3+3=6	Double 3 is 6	Half of 6 is 3
4+4=8	Double 4 is 8	Half of 8 is 4
5+5=10	Double 5 is 10	Half of 10 is 5
6+6=12	Double 6 is 12	Half of 12 is 6
7+7=14	Double 7 is 14	Half of 14 is 7
8+8=16	Double 8 is 16	Half of 16 is 8
9+9=18	Double 9 is 18	Half of 18 is 9
10+10=20	Double 10 is 20	Half of 20 is 10